Counting Shapes Worksheets **Name_____**

Match the group of objects to the correct number by counting each object in the rows and circle the correct number in the column to the right.
Numbers 11 - 15

Shapes	Numbers
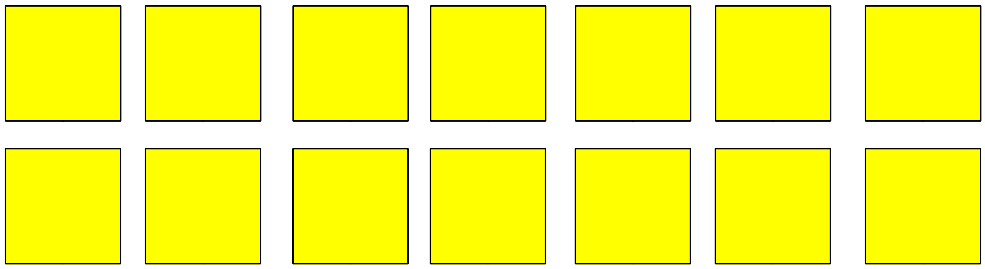	11 12 13 14 15
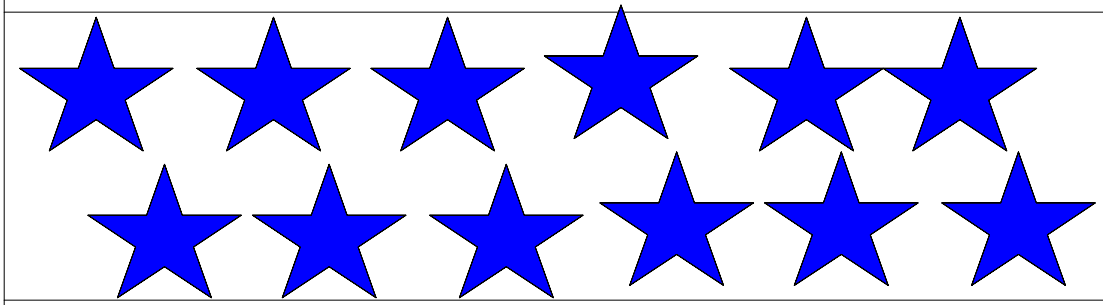	11 12 13 14 15
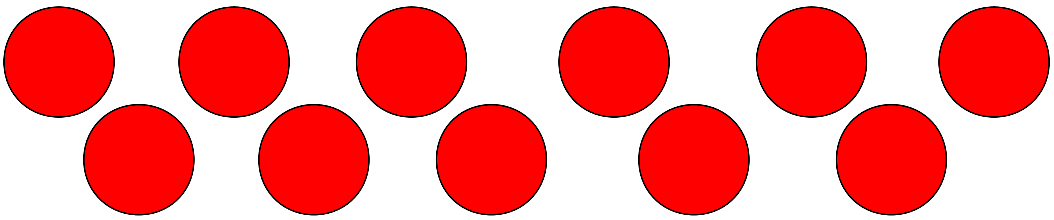	11 12 13 14 15
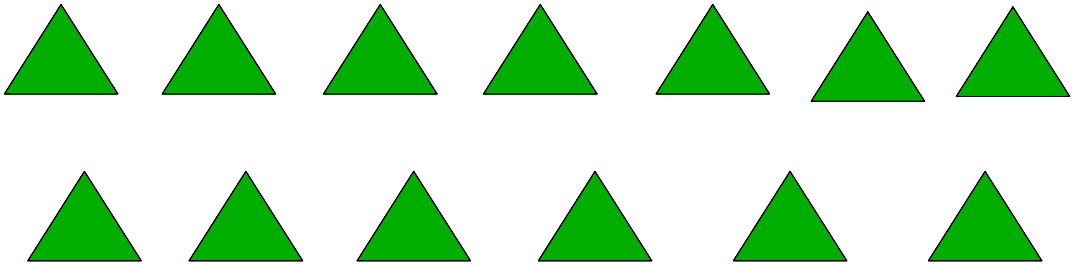	11 12 13 14 15
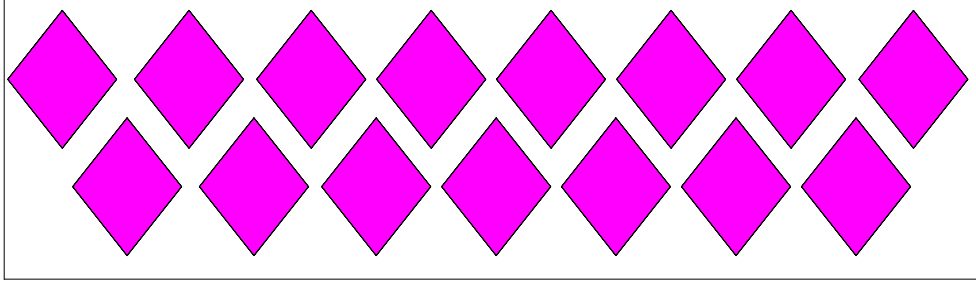	11 12 13 14 15