Counting Shapes Worksheets **Name_____**

Match the group of objects to the correct number by counting each object in the rows and circle the correct number in the column to the right.
Numbers 16 - 20

Shapes	Numbers
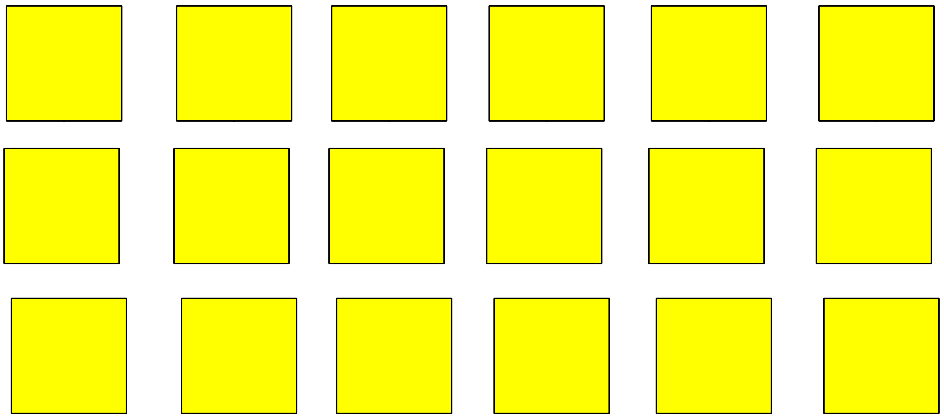	16 17 18 19 20
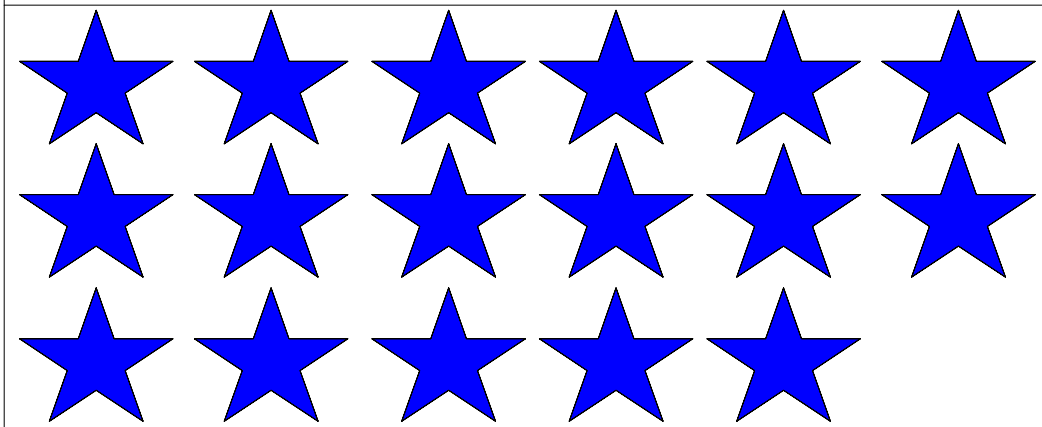	16 17 18 19 20
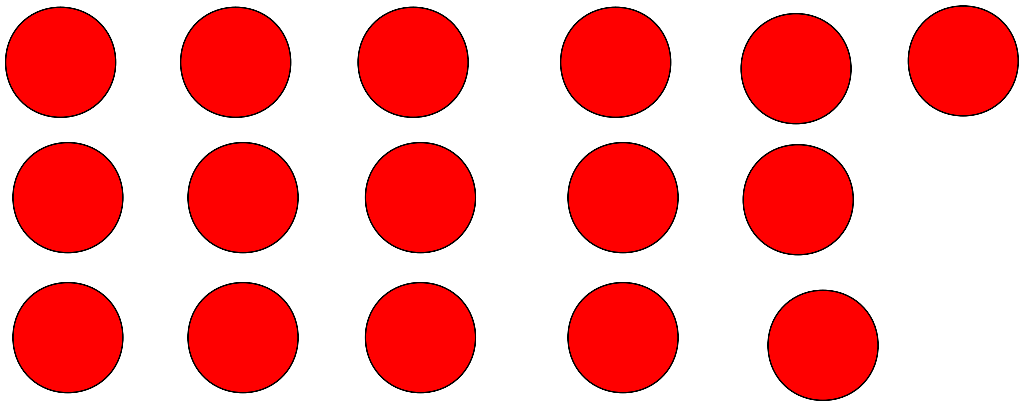	16 17 18 19 20

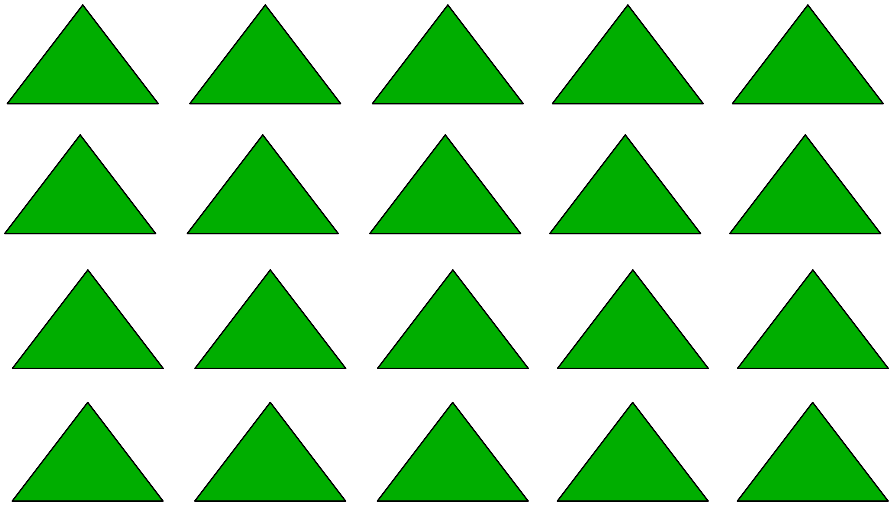	**16** **17** **18** **19** **20**
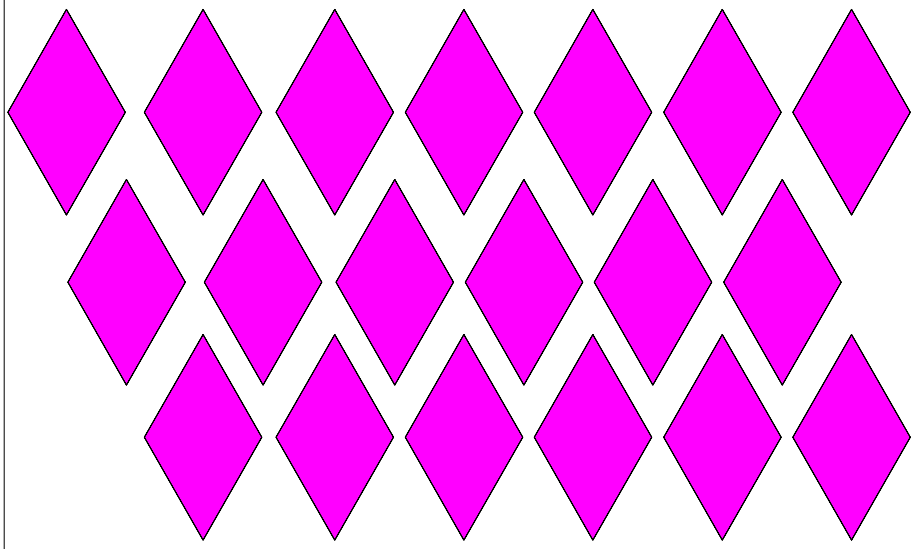	**16** **17** **18** **19** **20**